Area (a little harder this time)

Identify the shapes where the area can be calculated. Calculate the area of each compound shape.

1.

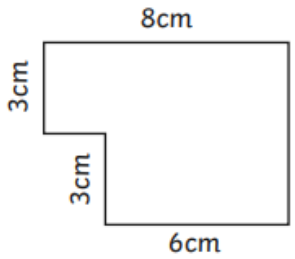

Total: _____

2.

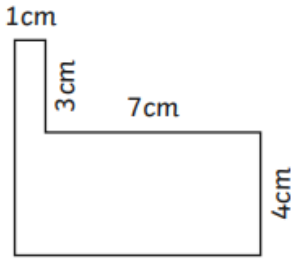

Total: _____

3.

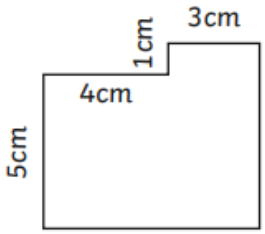

Total: _____

4.

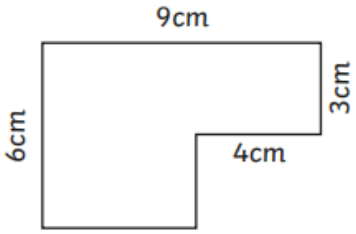

Total: _____

5.

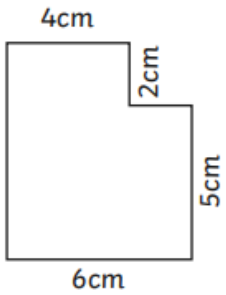

Total: _____

6.

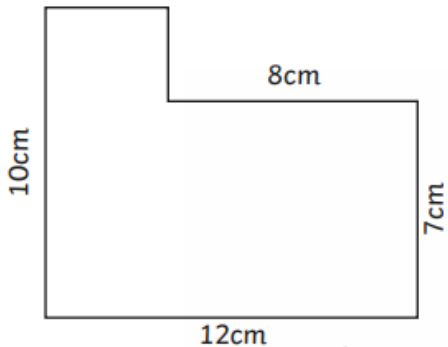

Total: _____