Area (challenge)

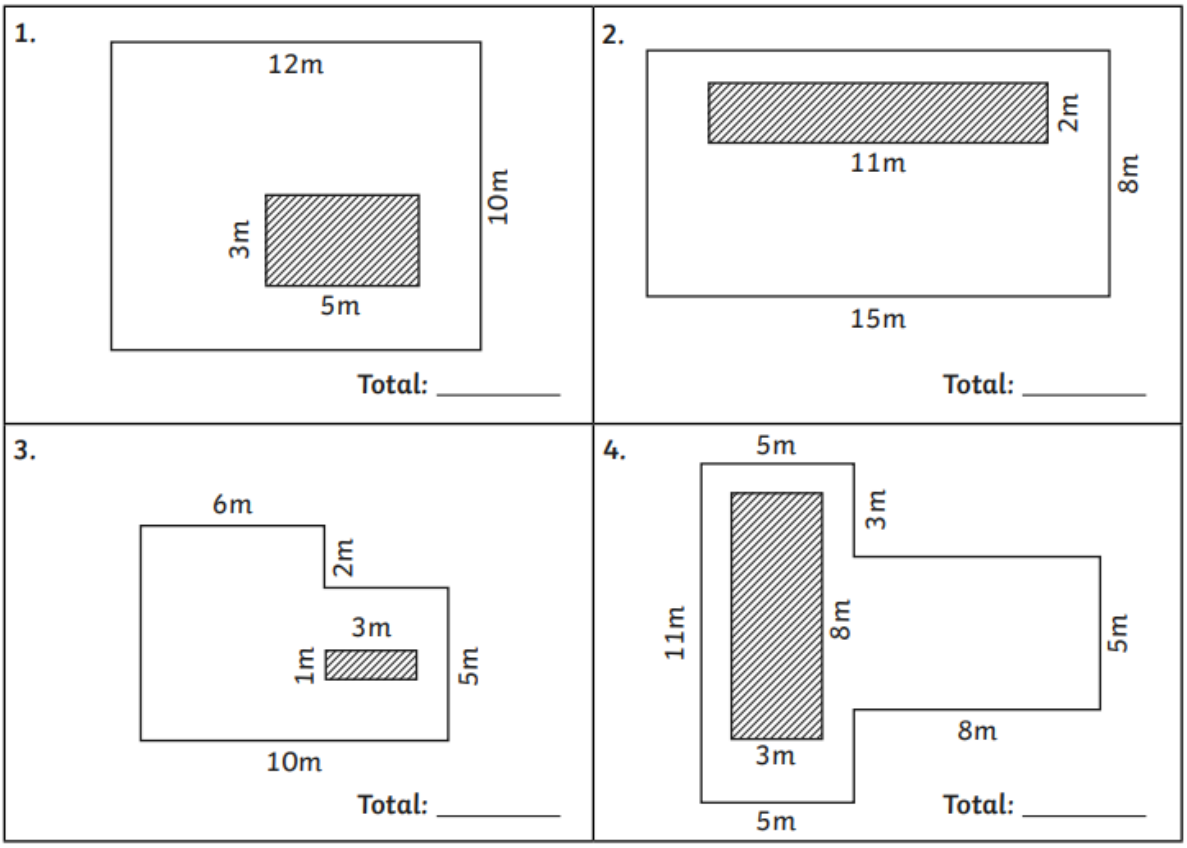

Calculate the area of the shape that is **not** shaded