Maths – Week Commencing 30/3/20

Activity 5

LO: To write the numbers 0-40 in numerals and words.

Recap

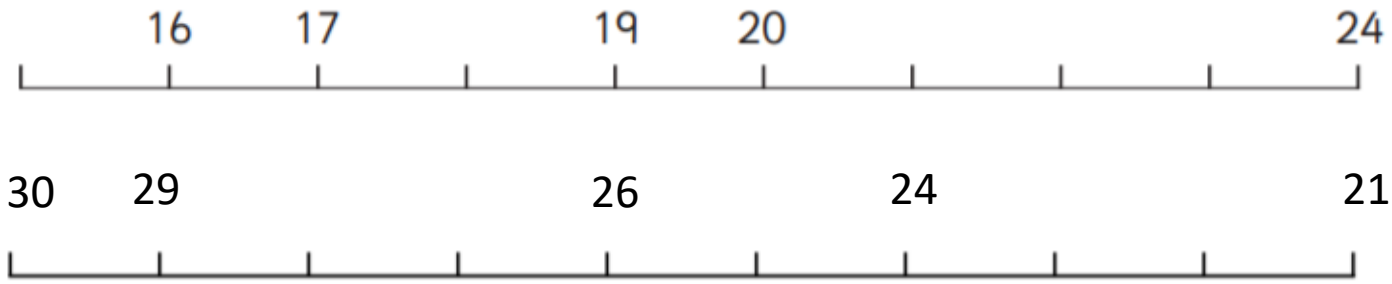

Fill in the missing numbers on the number lines.

1.

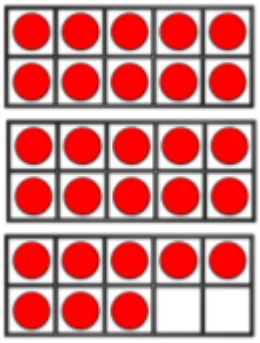

The two pictures of counters below both show the same amount. What number do they represent? Write the number in numerals and words.

Numeral _____

Words _____

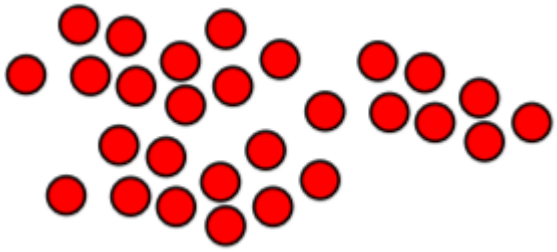

Which is easier to count and why?

_____

_____

2.

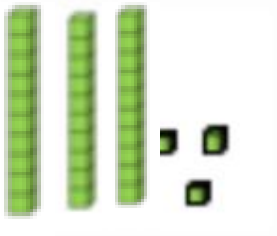

Count the objects and then write the correct number in words and numerals.

Numeral: _____

Words: _____

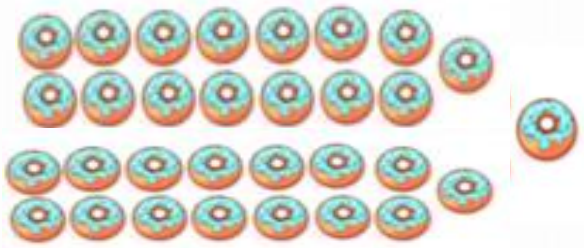

Numeral: _____

Words: _____

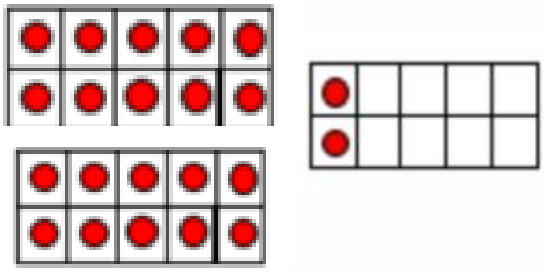

Numeral: _____

Words: _____

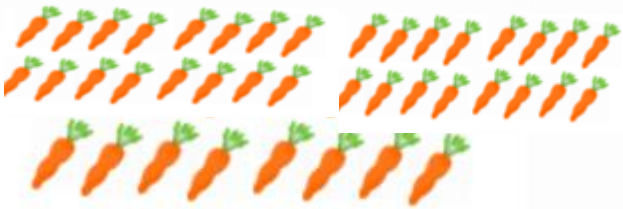

Numeral: _____

Words: _____

<u>Challenge</u>

Can you solve these anagrams?

OTFYR _____

NNEEEETVS _____

YTETNW ENIN _____

YITTRH ROFU _____